Chase-Riecken Musicianship Exam
LEVEL 8

Name _____

Teacher _____

SCORE (100 pts) _____

INTERVALS_____

1.

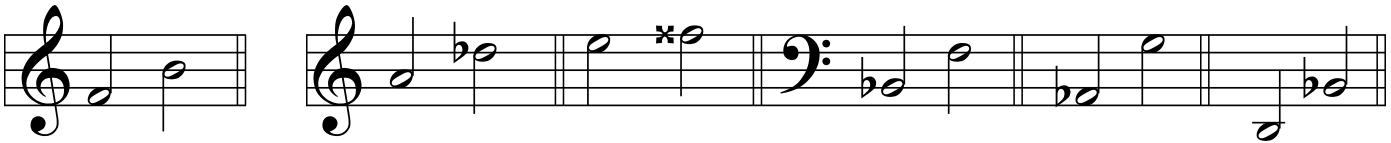

Write the quality and size of each interval. (5 pts)

Example
Aug 4th

_____ _____ _____ _____ _____

2.

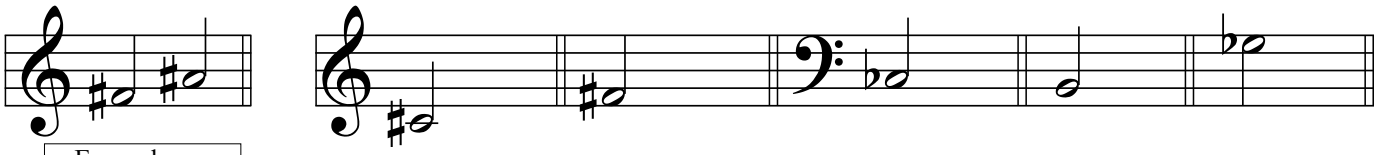

Draw melodic INTERVALS ABOVE each note. (5 pts)

Example
Maj 3rd

min 2nd Maj 6th Perf 5th Maj 3rd min 3rd

KEY SIGNATURES_____

1.

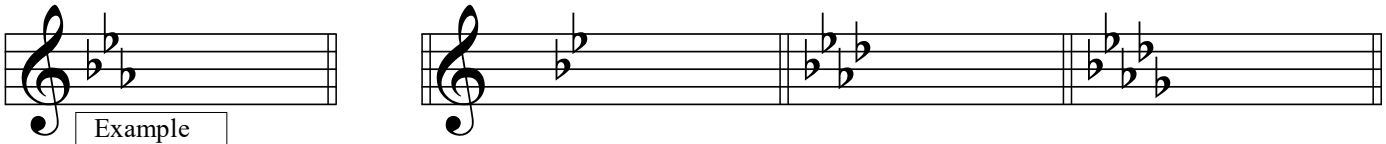

Name the KEY. (3 pts)

Example
c minor

_____ minor _____ minor _____ minor

2.

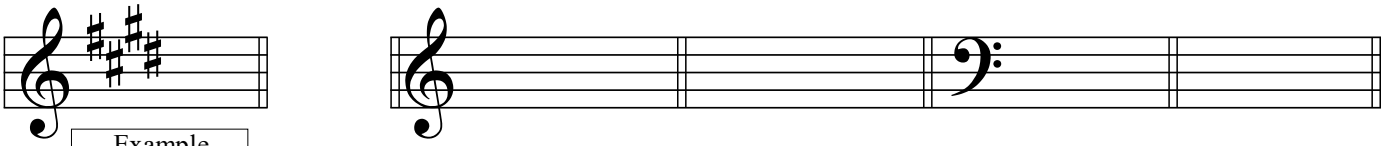

Draw the KEY SIGNATURE. (4 pts)

Example
C# minor

B Major f# minor b minor C# Major

Copyright © 2021 LVMTA

 Name _____

SCALES and CHORDS

1. **Name** the scale with a letter, the quality and form. (6 pts)

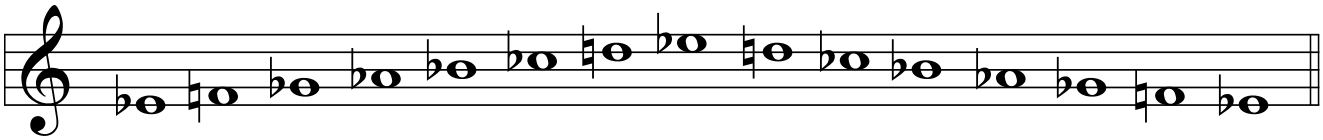

_____ _____ _____

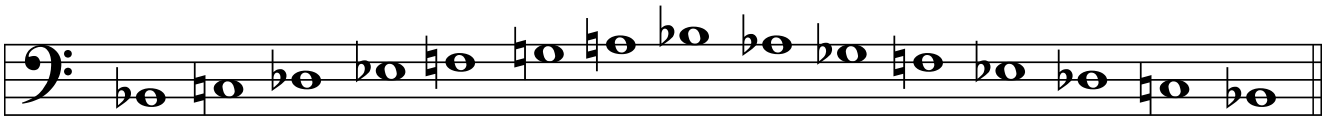

_____ _____ _____

2.

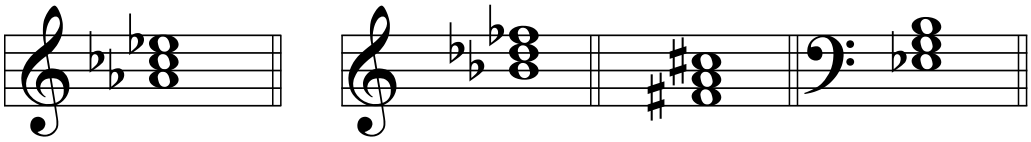

Name each triad and its quality. (3 pts)

Example
Ab min

_____ _____ _____

3.

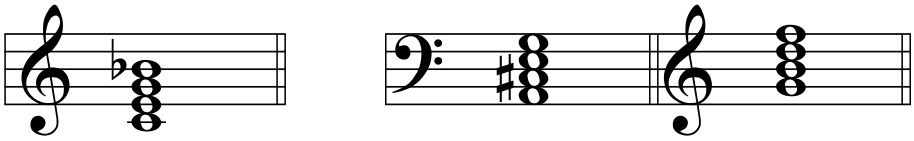

Name each Dominant 7th chord. (2 pts)

Example
C7

_____ _____

4.

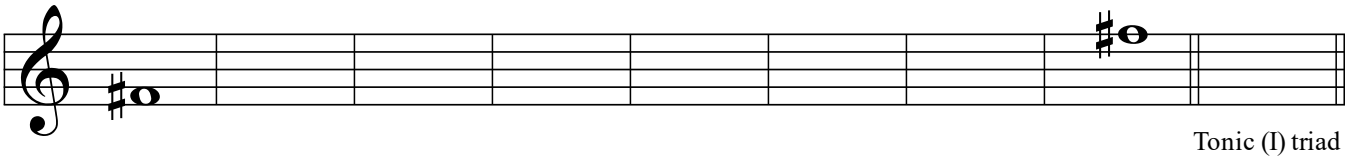

Draw F# Major scale adding accidentals. **DO NOT WRITE THE KEY SIGNATURE!** Draw the Tonic (I) triad in the last measure. (Scale 3 pts, triad 1 pt)

Tonic (I) triad

5.

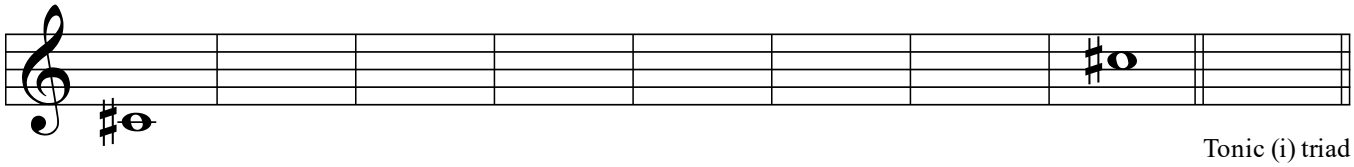

Draw C# natural minor scale adding accidentals. **DO NOT WRITE THE KEY SIGNATURE!** Draw the Tonic (i) triad in the last measure. (Scale 3 pts, triad 1 pt)

Tonic (i) triad

Scales and Chords, *continued*

6.

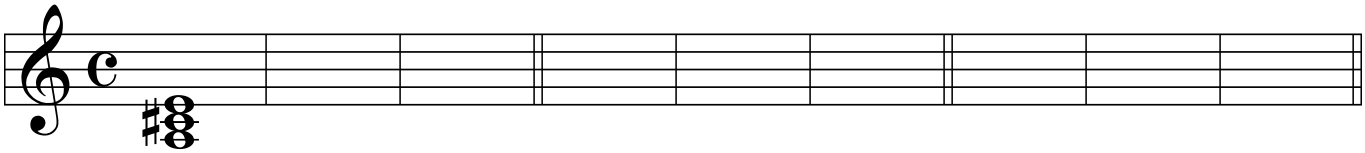

Draw the **I, IV, V chords** and their inversions in the **Key of A Major .** (8 pts)

A: I Root 1st 2nd IV Root 1st 2nd V Root 1st 2nd

7.

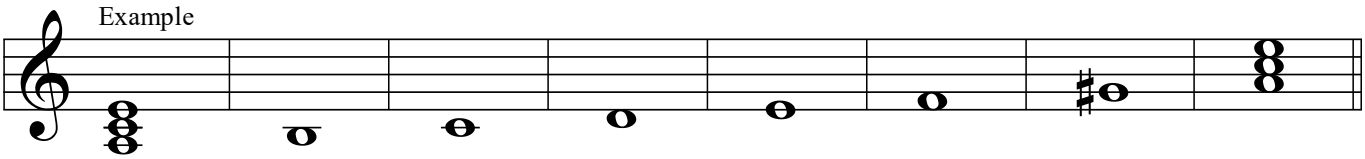

Draw a **triad** on each note of the **a harmonic minor scale.** Label each with a **Roman numeral and quality.** (12 pts)

i							i
min							min

RHYTHM_____

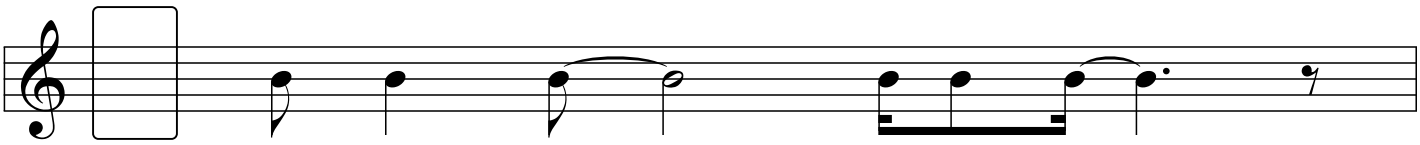

In the box, write the correct TIME SIGNATURE. (1 pt)

LEVEL 8 NAME_____

EAR TRAINING_____

Listen to the **SCALES**, **CHORDS**, and **INTERVALS** listed below. Number them (1, 2, 3, etc.) in the order you hear them. (15 pts)

SCALES	CHORDS	INTERVALS
_____ Natural Minor	_____ Maj (1st inv)	_____ Min 2nd
_____ Harmonic Minor	_____ Augmented	_____ Maj 2nd
_____ Melodic Minor	_____ Diminished	_____ Min 3rd
	_____ Min (1st inv)	_____ Maj 3rd
	_____ Dom 7th (root)	_____ Maj 6th
	_____ Dim. 7th (root)	_____ Min 7th

RHYTHMIC DICTATION_____

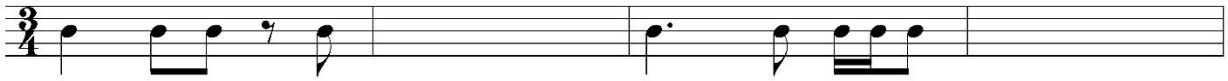

You will hear four measures of rhythm. Below you see only two measures of rhythm, with two empty measures.

1. _____ 2. _____

From the four choices below, select the rhythm that matches what you hear in each empty measure. Write the letter in the blank below each measure. (2 pts)

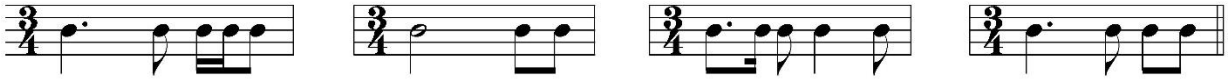

A B C D

HISTORY_____

You will hear an excerpt from each of three different compositions. For each excerpt, identify the piece, the composer, the composer's nationality, and the appropriate musical period. (12 points)

	Piece	Composer	Nationality	Musical Period
1				
2				
3				

LEVEL 8 NAME_____

VOCABULARY_____

Choose from the list of words to fill in the blanks. (10 pts)

Agitato	**Augmented**	**Cadence**	**Diminished**	**Glissando**
Ornament	**Scherzando**	**Turn**	**Trill**	**Sotto voce**

1. _____ A progression of two or more chords
2. _____ An ornament consisting of rapid alternating between two notes
3. _____ Sliding one or more fingers over the keys or strings of a keyboard or harp
4. _____ Increasing the size of an interval or chord by a ½ step.
5. _____ Playful
6. _____ Agitated
7. _____ An ornament consisting of four notes
8. _____ Reducing the size of an interval or chord by a ½ step
9. _____ Auxiliary notes associated with a main note
10. _____ In an undertone (*low voice*)

FORM_____

True or False (4 pts).

1. _____ An **Impromptu** is a Polish dance in 3/4 time.
2. _____ An **Etude** is designed as an exercise to improve technique.
3. _____ A **Polonaise** is characterized by its rhythm in 3/4 time.
4. _____ Most of the famous **Fugues** were written in the 19th century by Schubert and Chopin.