Chase-Riecken Musicianship Exam
LEVEL 9

Student _____

Teacher _____

SCORE (100 pts) _____

NOTATION _____

Intervals

1.

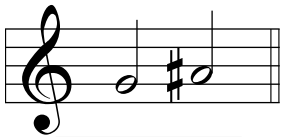

Name the QUALITY and SIZE of the INTERVALS. (4 pts)

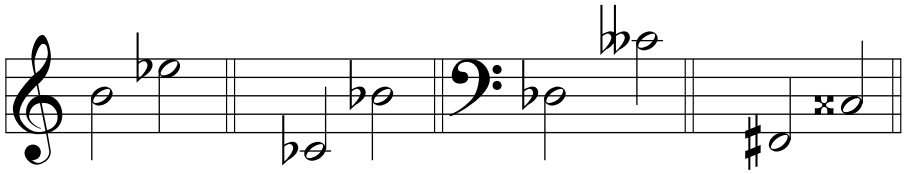

Example
Aug 2

_____ _____ _____ _____

2.

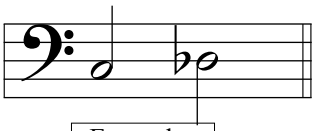

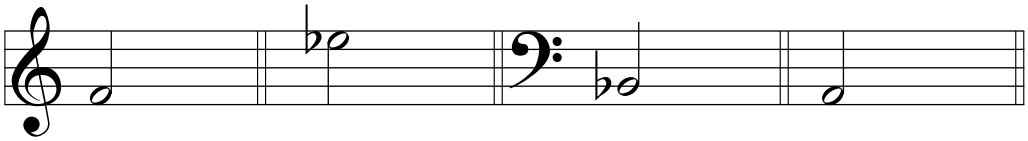

Draw the interval **above** the given note. (4 pts)

Example
min 2

min 7 min 3 dim 4 Aug 5

Key Signatures

1.

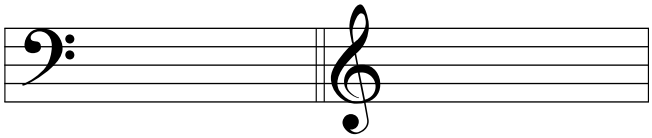

Draw the KEY SIGNATURES. (2 pts)

a# minor f minor

2. **Complete** the blank with the **relative** Major. (3pts)

c# minor = _____Major

f minor = _____ Major

gb minor = _____ Major

SCALES, CHORDS and CADENCES_____

1.

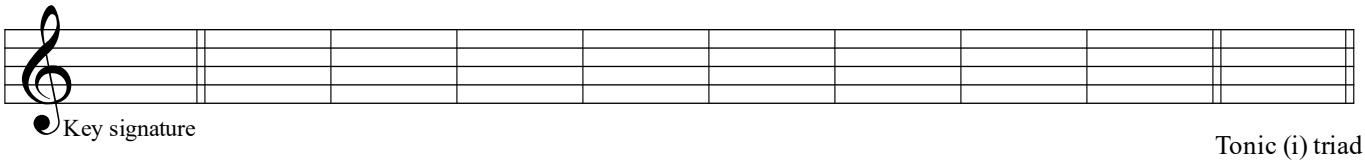

Draw Bb natural minor scale and tonic triad in whole notes. **Draw the key signature, do not draw accidentals.** (6 pts)

Key signature

Tonic (i) triad

Copyright © 2021 LVMTA

Level 9 p. 2 **Name _____**

2.

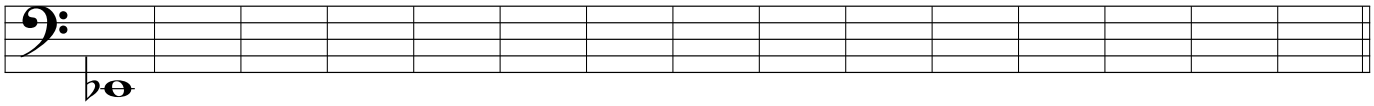

Draw e-flat MELODIC MINOR SCALE (up and down) Use whole notes. (7 pts)

3.

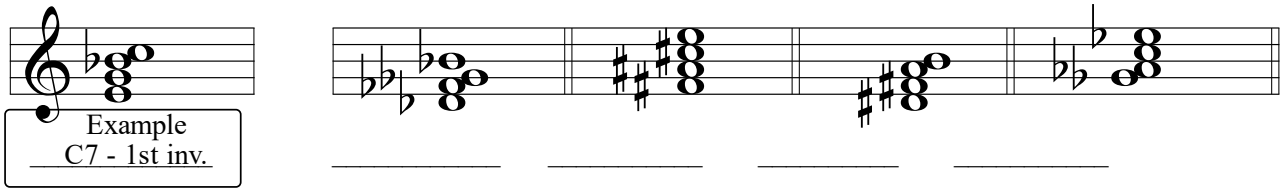

Name the DOMINANT 7th CHORD and its position - Rt, 1st, 2nd, 3rd inversion.(8 pts)

4.

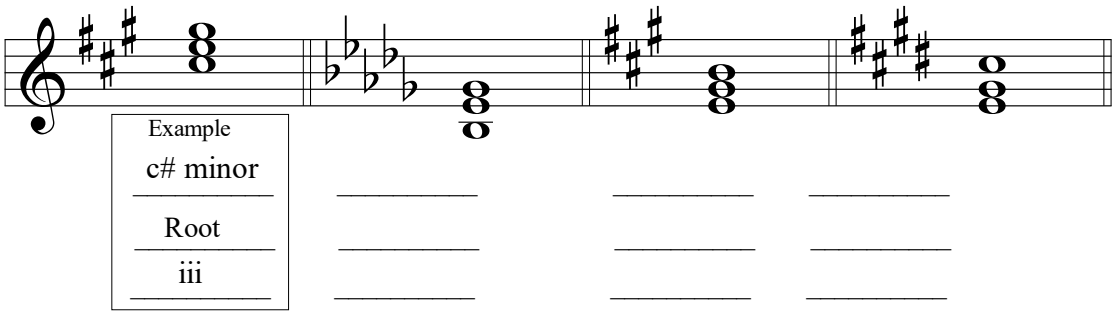

Name the (1) TRIAD and QUALITY (M m d A), the (2) POSITION (Rt, 1st, 2nd), and the (3) Roman NUMERAL (I ii iii, etc.) The keys are MAJOR. (9 pts)

5.

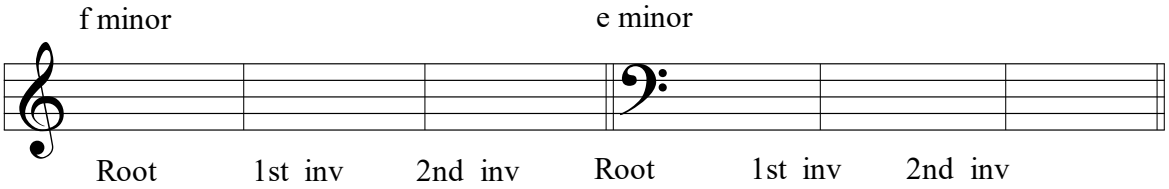

Draw the TRIADS and INVERSIONS adding accidentals as needed. (6 pts)

6.

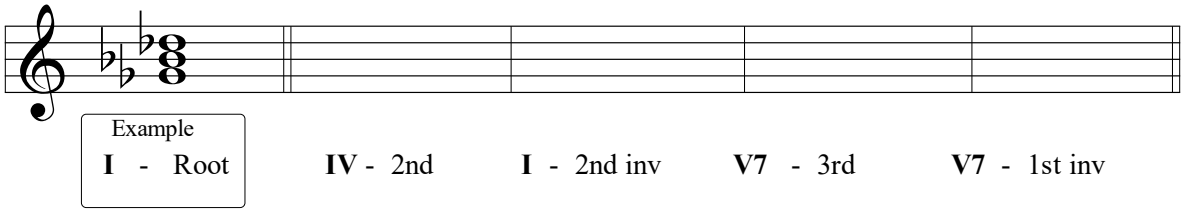

Draw the requested chords in the key of **B Major**. (4 pts)

7.

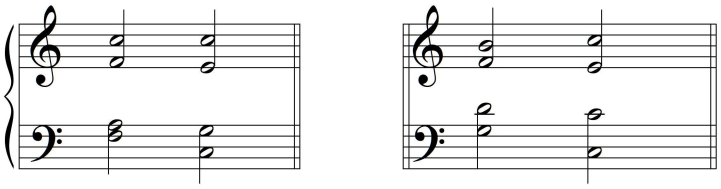

Identify the following cadences (2 pts):

_____ _____

LEVEL 9 NAME_____

EAR TRAINING_____

Listen to the **SCALES**, **CHORDS**, **INTERVALS** and **CADENCES** listed below. Number them in the order you hear them. (17 pts)

SCALES	**CHORDS**	**INTERVALS**	**CADENCES**
____ Natural Minor	____ Major (1st inv)	____ Minor 3rd	_____ Authentic
____ Harmonic Minor	____ Major (2nd inv)	____ Dim 4th	_____ Plagal
____ Melodic Minor	____ Minor (root)	____ Perfect 4th	
	____ Minor (2nd inv)	____ Dim 5th	
	____ Dominant 7th (root)	____ Min 6th	
	____ Diminished 7th (Root)	____ Maj 7th	

HISTORY_____

You will hear an excerpt from each of three different compositions. For each excerpt, identify the piece, the composer, the composer's nationality, and the appropriate musical period. (12 points)

	Piece	Composer	Nationality	Musical Period
1				
2				
3				

RHYTHMIC DICTATION_____

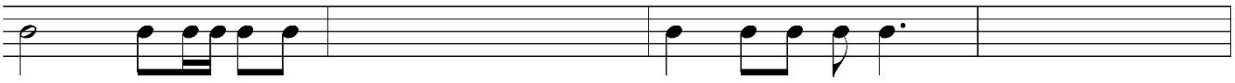

You will hear four measures of rhythm. Below you see only two measures of rhythm, with two empty measures.

1. _____ 2. _____

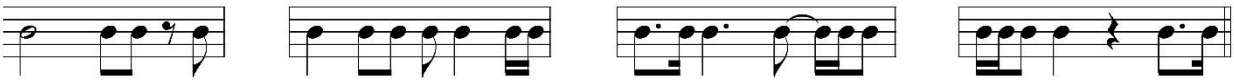

From the four choices below, select the rhythm that matches what you hear in each empty measure. Write the letter in the blank below each measure. (2 pts)

A B C D

LEVEL 9 NAME_____

VOCABULARY_____

Complete using the following words: (4 pts)

Authentic Tutti Diatonic Parallel p.d.l.t. Plagal Contrary En Bas

1. _____ cadence: V – I, or V7 - I
2. _____ means everyone in the orchestra plays
3. _____ motion: Moving in opposite directions
4. _____ means to play lower on the strings; halfway to the sounding board
5. _____ motion: Moving in the same direction
6. _____ cadence: IV – I, often found at the end of hymns
7. _____ means the notes included within a given key; not chromatic.
8. _____ means to play low on the string, next to the sounding board.

FORM_____

Complete the blanks choosing from the following words: (5 pts)

Toccata Scherzo Rondo Intermezzo Fantasia Concerto Rhapsody Sonata

1. A _____, written in ¾ time, literally means "joke".
2. A freestyle keyboard composition, the _____ is a work requiring extreme technical virtuosity.
3. A short, light piece placed between more serious sections, _____were composed in the 19th century by Schumann and Brahms.
4. Often based on popular, national or folk melodies, a _____ is a composition with no specific form.
5. The_____ is a composition for orchestra and solo instrument.